# Essential Maths Facts for Year 6

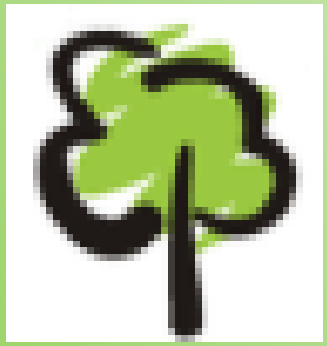

Times Tables

A strong knowledge of your times tables and their related division facts is essential for maths. They should be practised regularly and should be learnt out of order for easy re-call. These can be practised via TT Rockstars.

| X | 1 | 2 | 3 | 4 | 5 | 6 | 7 | 8 | 9 | 10 | 11 | 12 |
|---|---|---|---|---|---|---|---|---|---|---|---|---|
| 1 | 1 | 2 | 3 | 4 | 5 | 6 | 7 | 8 | 9 | 10 | 11 | 12 |
| 2 | 2 | 4 | 6 | 8 | 10 | 12 | 14 | 16 | 18 | 20 | 22 | 24 |
| 3 | 3 | 6 | 9 | 12 | 15 | 18 | 21 | 24 | 27 | 30 | 33 | 36 |
| 4 | 4 | 8 | 12 | 16 | 20 | 24 | 28 | 32 | 36 | 40 | 44 | 48 |
| 5 | 5 | 10 | 15 | 20 | 25 | 30 | 35 | 40 | 45 | 50 | 55 | 60 |
| 6 | 6 | 12 | 18 | 24 | 30 | 36 | 42 | 48 | 54 | 60 | 66 | 72 |
| 7 | 7 | 14 | 21 | 28 | 35 | 42 | 49 | 56 | 63 | 70 | 77 | 84 |
| 8 | 8 | 16 | 24 | 32 | 40 | 48 | 56 | 64 | 72 | 80 | 88 | 96 |
| 9 | 9 | 18 | 27 | 36 | 45 | 54 | 63 | 72 | 81 | 90 | 99 | 108 |
| 10 | 10 | 20 | 30 | 40 | 50 | 60 | 70 | 80 | 90 | 100 | 110 | 120 |
| 11 | 11 | 22 | 33 | 44 | 55 | 66 | 77 | 88 | 99 | 110 | 121 | 132 |
| 12 | 12 | 24 | 36 | 48 | 60 | 72 | 84 | 96 | 108 | 120 | 132 | 144 |

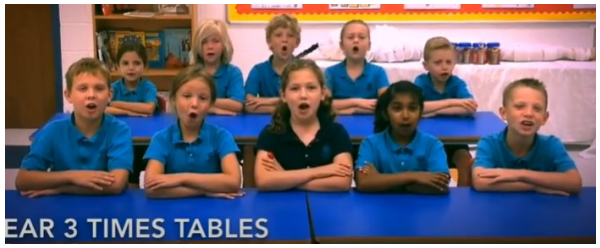

Learning by rote is a popular way for children to recall their times table. The following link is on Youtube and has been popular with our Year 6 children.
https://www.youtube.com/watch?v=jf2BHuSbt_Y
Alternatively, type in 'Year 3 Rolling Numbers.'

Example SATs questions

**4** This table shows the heights of three mountains.

| Mountain | Height in metres |
|---|---|
| Mount Everest | 8,848 |
| Mount Kilimanjaro | 5,895 |
| Ben Nevis | 1,344 |

How much higher is Mount Everest than the **combined height** of the other two mountains?

Here is a number pyramid.

The number in a box is the **product** of the two numbers below it.

Write the missing numbers.

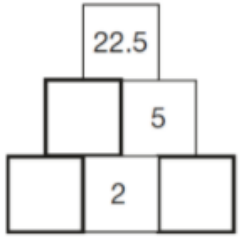


A shop sells batteries in **packs of four** and **packs of two**.

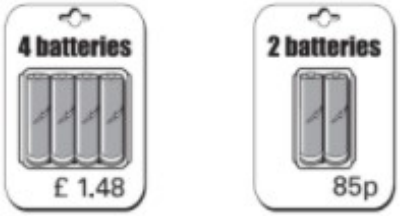


Simon and Nick want two batteries each.

They buy a **pack of four** and share the cost equally.

How much does each pay?

**4** This table shows the number of people living in various towns in England.

| Town | Population |
|---|---|
| Bedford | 82,448 |
| Carlton | 48,493 |
| Dover | 34,087 |
| Formby | 24,478 |
| Telford | 166,640 |

What is the **total** of the numbers of people living in Formby and in Telford?

What is the **difference** between the numbers of people living in Bedford and in Dover?

# 4 Operations Key Language

| + | - |
|---|---|
| Sum | Less |
| Find the sum of | Less than |
| Plus | Leave |
| Total | Difference |
| Find the total of | Find the difference |
| Add | What is the difference be- |
| More than | tween |
| Make | Minus |
| Addition | Subtract |
| Altogether | Take away |
| Together | Take from |
| And | Fewer |
| More than | Left |
| Total | How much more |
| Cobined | |

| x | ÷ | = |
|---|---|---|
| Multiply | Divide | Equal to |
| product | Divided by | Equals |
| Groups of | Divided into | The same as |
| Lots of | Divided equally | |
| Multiplication | Share equally | |
| Multiplied by | Share | |
| Times | Equal groups of | |
| Multiple of | | |
| Repeated addition | | |

## Example SATs questions

Write the missing numbers to make this **multiplication** grid correct.

| × | □ | □ |
|---|---|---|
| 9 | 63 | 54 |
| □ | 56 | 48 |

The number **20** goes in **two** of the squares of this multiplication grid.

Tick (✓) the two squares where 20 goes.

| × | 1 | 2 | 3 | 4 | 5 |
|---|---|---|---|---|---|
| 1 | | | | | |
| 2 | | | | | |
| 3 | | | | | |
| 4 | | | | | |
| 5 | | | | | |

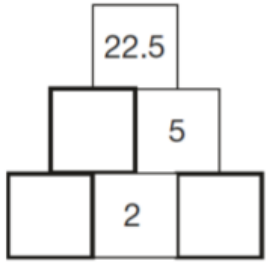

Here is a number pyramid.

The number in a box is the **product** of the two numbers below it.

Write the missing numbers.

$167 \times 4 =$

$0.9 \times 200 =$

Explain how you can use this fact to find the answer to **18 × 326**

$5{,}542 \div 17 = 326$

A group of friends earns £80 by washing cars.

They share the money **equally**.

They get £16 each.

How many friends are in the group?

$581 \div 7 =$

# Time

## Simple Facts

- 60 seconds in a minute
- 60 minutes in an hour
- 24 hours in a day (12 hours in half a day)
- 7 days a weeks
- 52 weeks in a year
- 4 weeks in a month (roughly)
- 365 days in a year
- 366 days in a leap year (once every four years)
- In a leap year February has one additional day.

30 days hath September,
April, June and November
All the rest have 31,
Except for February alone,
Which has 28 days clear,
And 29 in each leap year.

## Months of the Year (in order)

January
February
March
April
May
June
July
August
September
October
November
December

**Purchasing analogue watch for your child can be extremely helpful for them to learn the time. Often, children can read digital time but cannot convert this knowledge when looking at an analogue clock in their everyday life.**

12 Midnight = 00.00
1 am = 01.00
2am = 02.00
3am = -3.00
4am = 04.00
5am = 05.00
6am = 06.00
7am = 07.00
8am = 08.00
9am = 09.00
10am= 10.00
11am = 11.00

12 Noon / midday = 12.00
1pm = 13.00
2pm = 14.00
3pm = 15.00
4pm = 16.00
5pm = 17.00
6pm = 18.00
7pm = 19.00
8pm = 20.00
9pm = 21.00
10pm = 22.00
11pm = 23.00

Example SATs questions

Write three factors of 30 that are **not** factors of 15

Write **all** the common multiples of 3 and 8 that are **less than 50**

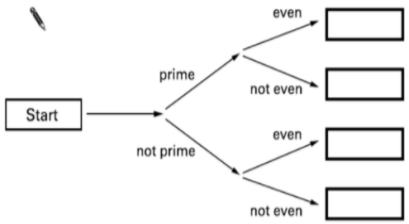

Here is a diagram for sorting numbers.

Write these three numbers in the correct boxes.

You may not need to use all of the boxes.

9 17 20

Write **all** the numbers between 50 and 100 that are **factors of 180**

**1** Here is a diagram for sorting numbers.

Write **one number** in each box

One is done for you.

| | multiple of 5 | **not** a multiple of 5 |
|---|---|---|
| multiple of 3 | 30 | |
| **not** a multiple of 3 | | |

# Factors and Multiples

Factors are all the numbers which, when multiplied together in pairs, produce the original number. i.e.

The factors of 12 are:

1 and 12 (1x12=12)
2 and 6 (2x6=12)
3 and 4 (3x4=12)

Numbers which have only one pair of factors (1 and itself) are known as prime numbers: 17 is prime number because the only pair of factors are 1 and 17.

Common factors—these are numbers which are factors for two different numbers i.e. the common factors of 12 and 20 are 1, 2 and 4 because these number divide exactly into both original numbers. This is important when working with fractions.

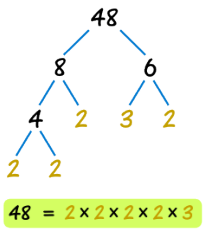

Prime factors are the factors of a given number which, when taken to its full extent, are prime. They can be shown as a prime factor tree and, when all of them are multiplied together, they will produce the original number.

**Tip:**
**Factors are always the number or smaller**
**Multiples are always the number or bigger.**

Multiples

Multiples are effectively extended times tables. The multiples of any number are the numbers into which the original number can be divided exactly. For example:

The multiples of 2 are 2, 4, 6, 8, 10, 12, 14, 16, 18, 20, 22, 24, 26, 28, 30 and any other number which can be divided by 2.

The multiples of 5 are 5, 10, 15, 20, 25, 30, 35, 40, 45, 50, 55, 60, 65, 70, 75, 80 and any other number which can be divided by 5.

Common multiples are the multiples which apply to two different numbers. I.E. the common multiples for 3 and 4 below 30 are:

312 and 24 as these are multiples for both 3 and 4.

## Example SATs time questions:

**7** Write the missing numbers.

60 months = ☐ years

72 hours = ☐ days

84 days = ☐ weeks

Complete each sentence using a number **from the list below.**

120 240 600

1,440 3,600 6,000

There are ☐ seconds in an hour.

There are ☐ minutes in a day.

**9** Here is part of the bus timetable from Riverdale to Mott Haven.

| | | | | |
|---|---|---|---|---|
| Riverdale | 10:02 | 10:12 | 10:31 | 10:48 |
| Kingsbridge | 10:11 | 10:21 | 10:38 | 10:55 |
| Fordham | 10:28 | 10:38 | 10:54 | 11:11 |
| Tremont | 10:36 | 10:44 | 11:00 | 11:17 |
| Mott Haven | 10:53 | 11:01 | 11:17 | 11:34 |

How many minutes does it take the 10:31 bus from Riverdale to reach Mott Haven?

☐ minutes

Mr Evans is at Fordham at 10:30

What is the **earliest** time he can reach Tremont on the bus?

☐

What is 444 minutes in hours and minutes?

☐ hours ☐ minutes

# Angles

- The angles on a straight line add up to 180°
- The angles around a point add up to 360°
- Internal angles of a triangle add up to 180°
- The angles of a quadrilateral add up to 360°
- Other 2d shapes—for every additional angle add a further 180° (Pentagon, 5 angles = 360° +180° = 540°, hexagon, 6 angles = 540° + 180° = 720°, and so on)
  The formula (n-2) x 180 can be used to calculate the interior angles of any regular shape (n= the number of sides on the shape)

Acute angle = less than 90°

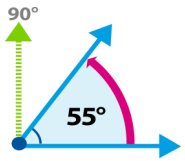


Right angle = 90°

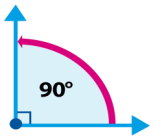


Obtuse angle = greater than 90° but less than 180°

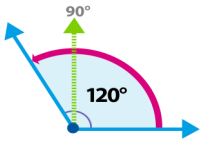


Reflex angle = greater than 180°

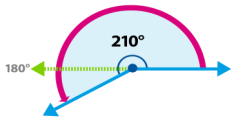


Half turn or angle on a straight line

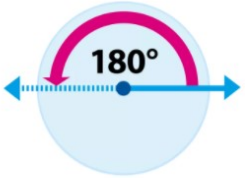


Half turn

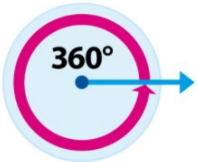

Full turn

Full turn

Examples of SATs questions

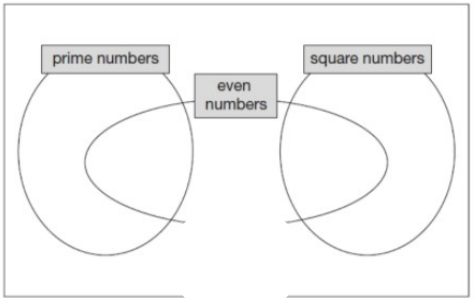

Write each number in its correct place on the diagram.

16 17 18 19

**18** A **square** number and a **prime** number have a total of 22

What are the two numbers?

☐ + ☐ = 22

square number  prime number

Find two **square numbers** that total 45

☐ + ☐ = 45

Here is a sorting diagram for numbers.

Write a number **less than 100** in each space.

| | even | **not** even |
|---|---|---|
| a square number | | |
| **not** a square number | | |

Squares, Cubes and Primes

Square numbers are the result when a root number is multiplied by itself i.e. 5 squared ($5^2$) is 5x5 = 25. 25 is a square number.
Cube numbers are the result of a root number being multiplied byt itself and the answer being multiplied byt the root number again i.e 5 cubed ($5^3$) is 5x5x5 = 125

| Root number | Squared | Cubed |
|---|---|---|
| 1 | 1 | 1 |
| 2 | 4 | 8 |
| 3 | 9 | 27 |
| 4 | 16 | 64 |
| 5 | 25 | 125 |
| 6 | 36 | 216 |
| 7 | 49 | 343 |
| 8 | 64 | 512 |
| 9 | 81 | 729 |
| 10 | 100 | 1000 |
| 11 | 121 | 1331 |
| 12 | 144 | 1728 |

Prime numbers are those numbers which only have 1 and itself as factors.
2 is the only even prime number.
1 is not a prime number.

Prime Numbers are infinite but the primes below 100 are:

2, 3, 5, 7,
11, 13, 17,
23,
31, 37,
41, 43, 47,
53, 59,
61, 67,
71, 73, 79,
83, 89,
97

Example SATs angles questions:

**13**

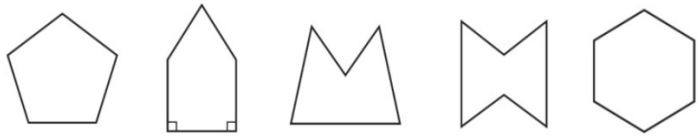

Circle the **pentagon** with exactly **four acute angles**.

**7**

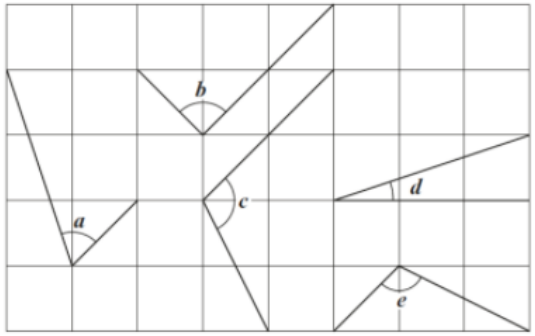

Here are five angles marked on a grid of squares.

Write the letters of the angles that are **obtuse**.

Write the letters of the angles that are **acute**.

**15**

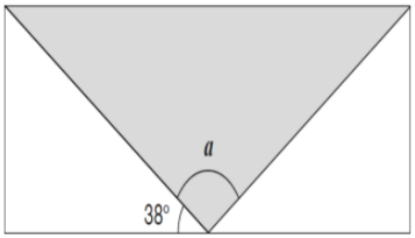

A shaded **isosceles** triangle is drawn inside a rectangle.

Not to scale

Calculate the size of angle ***a***.

# 2d Shape

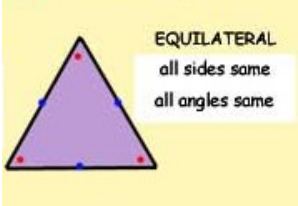

Equilateral Triangle
All sides and internal angles are equal

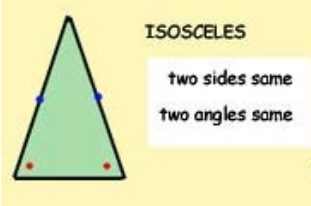

Isosceles Triangle
2 equal length sides and 2 equal angles

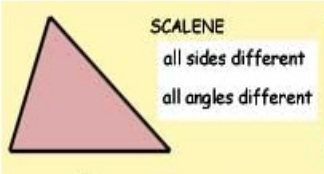

Scalene Triangle
All 3 sides are different lengths, all angles are different.

Regular shapes - shapes which have equal length sides and equal angles
Irregular Shapes—shapes which have unequal length sides and unequal angles.

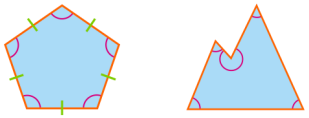

Pentagon—5 sides
Regular Irregular

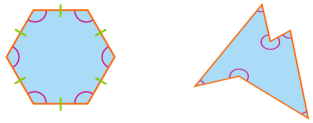

Hexagon—6 sides
Regular Irregular

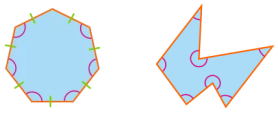

Heptagon—7 sides
Regular Irregular

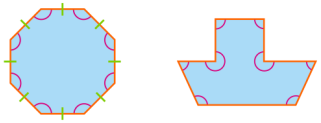

Octagon—8 sides
Regular Irregular

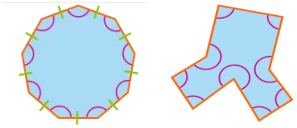

Nonagon—9 sides
Regulaar Irregular

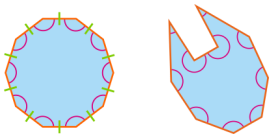

Decagon—10 sides
Regular Irregular

Quadrilaterals—4 sided shapes with straight lines

Square

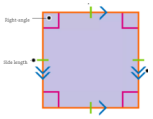

Oblong/Rectangle

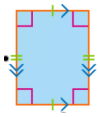

Rhombus

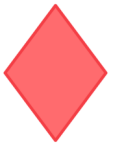

Kite

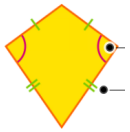

Parallelogram

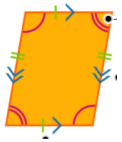

Trapezium

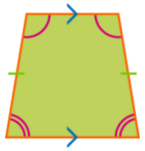

# Example SATs questions

Complete this table to show the numbers to the **nearest 100**

| | rounded to the nearest hundred |
|---|---|
| 316 | 300 |
| 3162 | |
| 31628 | |
| 316281 | |

Amy chooses two of these cards.

11 23 33 43

She adds the numbers on her two cards together.
She rounds the result to the nearest 10

Her answer is 60

Which two cards did Amy choose? ☐ and ☐

Write in the missing numbers.

| Number | Rounded to the nearest **whole** number |
|---|---|
| 5.05 | |
| 5.55 | |
| 4.45 | |
| 4.54 | |

## Rounding

Rounding is skill which can be extremely useful when estimating answers to complex calculations but it also a skill tested within SATs papers.

| TH | H | T | U | . | ths |
|---|---|---|---|---|---|
| 2 | 4 | 6 | 5 | . | 9 |

To round to the nearest ten first we must look at the tens column. We have 6 tens so we know the number will either round up to 2470 or down to 2460. Next we must look in the units column. If it is 5 or more then we round up, if it is 4 or less we round down. As 5 is in the units, we round up to 2470.

This procedure follows for rounding to nearest thousand, hundred, unit, or tenth. The only thing that alters is the column we look in so:

2465.9 rounded is:

2000—to the nearest thousand
2500—to the nearest hundred
2470—to the nearest ten
2455—to the nearest unit

Rounding to the nearest tenth/hundredth.
Example:

3.456 rounded to 2 decimal places/nearest hundredth = 3.46
3.456 round to 1 decimal place/nearest tenth = 3.5

## Circle

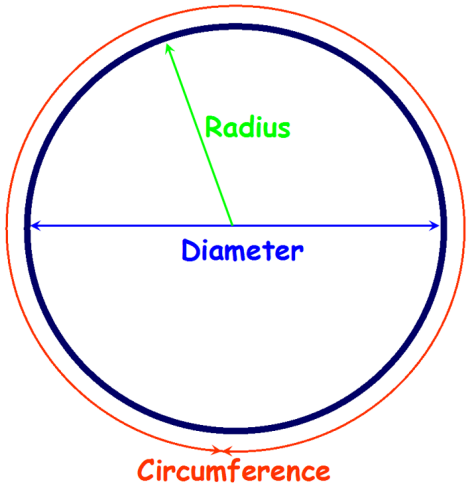


Circumference—the distance around the outside of the circle (it's perimeter).

Diameter—the width of the circle crossing the centre from one side to the other.

Radius—the distance from the centre of the circle to

Example SATs questions

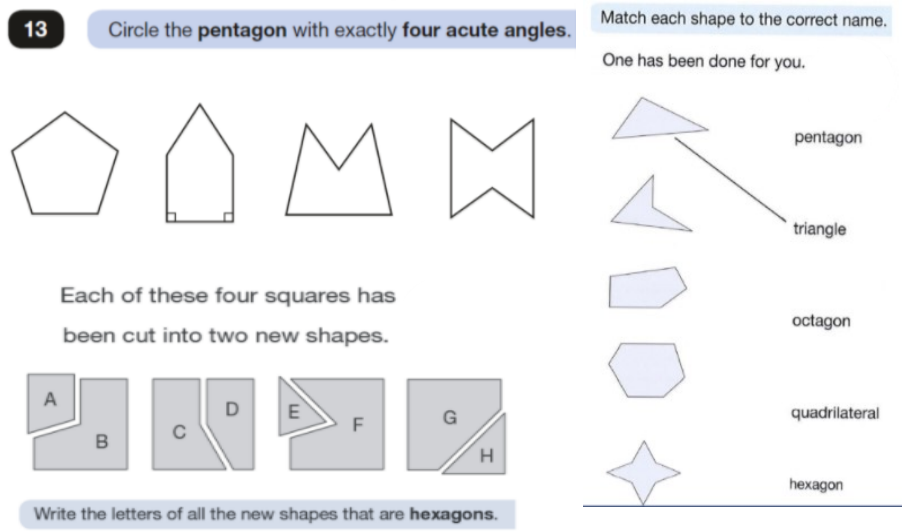


A bicycle wheel has a diameter of 64 cm.

What is the **radius** of the bicycle wheel?

# 3d Shape

Cube

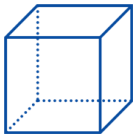

Cuboid

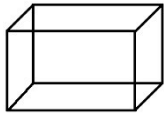

Cylinder

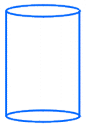

Cone

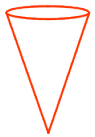

Triangular Based Pyramid

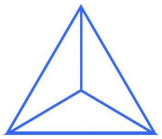

Square based pyramid

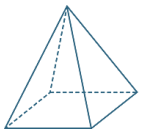

Pentagonal based pyramid

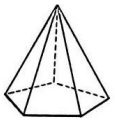

Triangular Prism

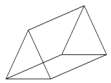

Hexagonal prism

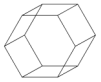

Sphere

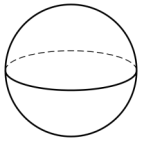

Hemisphere

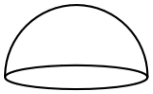

Octahedron

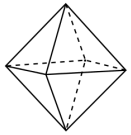

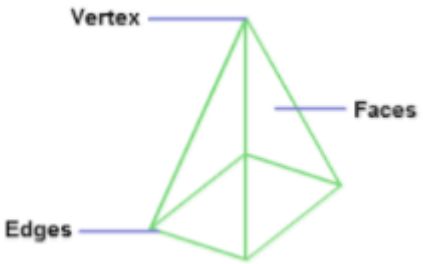


Vertex—the ‘corners’ of the shape.

Face—the side of the shape

Edge—the joint of two faces

# Example SATs questions

Write the missing number to make this **division** correct.

75 ÷ ☐ = 7.5

Complete these calculations.

15 × 100 = ☐

☐ × 10 = 1500

☐ ÷ 100 = 150

150 ÷ 10 = ☐

Here are five number cards.

0.47 | 10 | 100 | 1000 | 4.07

Use **four** of the cards to complete these calculations.

47 ÷ ☐ = ☐

☐ × ☐ = 40.7

2,345 × 1,000 =

# Place Value and multiplying/dividing by 10, 100 and 1000

| TM | M | HTH | TTH | TH | H | T | U | . | ths | hths | thths |
|---|---|---|---|---|---|---|---|---|---|---|---|
| Tens of Millions | Millions | Hun-dred of Thou-sands | Tens of Thou-sands | Thou-sands | Hun-dred | Tens | Units/ Ones | Dec ima l Poi nt | Tenths | Hun-dredths | thou-sandths |
| 4 | 2 | 7 | 5 | 6 | 4 | 6 | 2 | . | 5 | 4 | 3 |

Forty-Two million, seven hundred and fifty-six thousand four hundred and sixty-two point five four three

Multiplying by 10, 100 and 1000—count the zeroes then move the digits the same number of places to the left. The decimal point DOES NOT MOVE it is a fixed point. Gaps are plugged with a zero (you do not ADD a zero—ever!).

| | | | | | | | | | | | |
|---|---|---|---|---|---|---|---|---|---|---|---|
| | | | | | 4 | 5 | 3 | . | 6 | | |
| X10 | | | | 4 | 5 | 3 | 6 | | | | |
| X100 | | | 4 | 5 | 3 | 6 | 0 | | | | |
| x1000 | | 4 | 5 | 3 | 6 | 0 | 0 | | | | |

Dividing by 10, 100 and 1000—count the zeroes the move the digits the same number of places to the right. The decimal point DOES NOT MOVE it is a fixed point. Gaps are plugged with a zero.

| | | | | | | | | | | | |
|---|---|---|---|---|---|---|---|---|---|---|---|
| | | | | | 4 | 5 | 3 | | | | |
| ÷10 | | | | | | 4 | 5 | . | 3 | | |
| ÷100 | | | | | | | 4 | . | 5 | 3 | |
| ÷100 | | | | | | | 0 | . | 4 | 5 | 3 |

These facts can then be used to help with other calculations i.e. 50 x 70

5 x 7 = 35

50 x 7 = 350

50 x 70 = 3500

# Example SATs questions

Here are diagrams of some 3-D shapes.

Tick each shape that has the same number of faces as vertices.

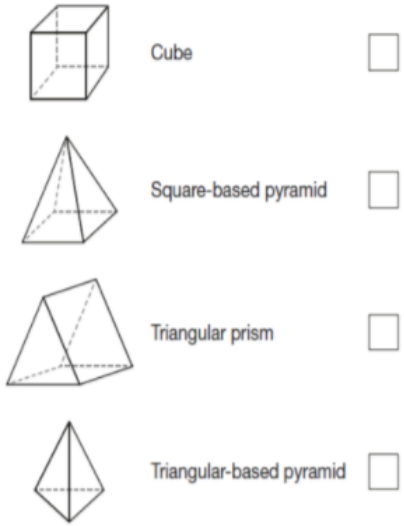


On each net draw **one more dot** so that each cube will have dots on **opposite** faces.

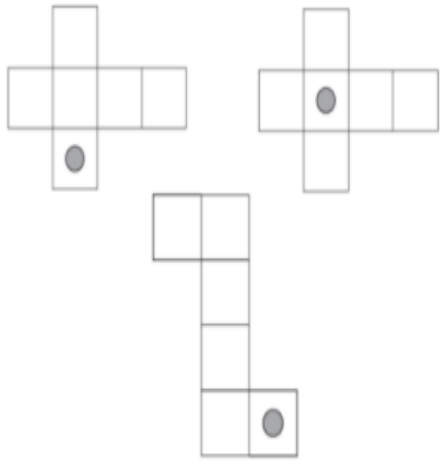

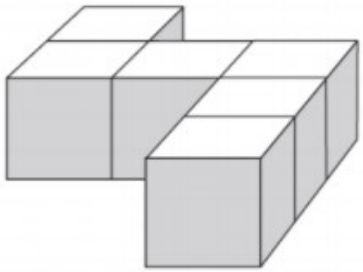

Emily has 6 cubes.

She sticks them together to make this model.

She paints the sides of the model grey all the way round.

She leaves the top and the bottom of the model white.

How many of the cubes in the model have **exactly two** faces painted grey?

## Fractions, Decimals and Percentages

Fractions, decimals and percentages can be easily converted through the methods we have taught you at school but some of them need to be remembered to help with speed during tests. This is especially helpful when ordering a mixture of fractions, decimals and percentages.

| Fraction | Decimal | Percentage |
|---|---|---|
| 1/2 | 0.5 | 50% |
| 1/4 | 0.25 | 25% |
| 3/4 | 0.75 | 75% |
| 1/10 | 0.1 | 10% |
| 1/5 | 0.2 | 20% |
| 3/10 | 0.3 | 30% |
| 2/5 | 0.4 | 40% |
| 3/5 | 0.6 | 60% |
| 7/10 | 0.7 | 70% |
| 4/5 | 0.8 | 80% |
| 9/10 | 0.9 | 90% |
| 1/100 | 0.01 | 1% |
| 2/100 | 0.02 | 2% |
| 3/100 | 0.03 | 3% |
| 4/100 | 0.04 | 4% |
| 5/100 | 0.05 | 5% |

## Example SATs questions

$3^2 + 10 =$

$50 + (36 \div 6) =$

$20 - 4 \times 2 =$

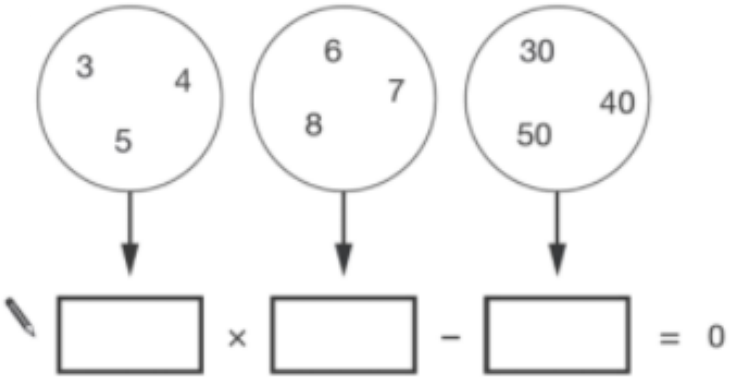

Write one number from each circle to make this calculation correct.

Write the correct sign **>**, **<** or **=** in each of the following.

$(10 + 5) - 9 \quad \square \quad (10 + 9) - 5$

$3 \times (4 + 5) \quad \square \quad (3 \times 4) + 5$

$(10 \times 4) \div 2 \quad \square \quad 10 \times (4 \div 2)$

# BODMAS

BODMAS is the order in which operations within a calculation must be completed.

B = Brackets
O/I= Orders (also known as powers)/ Indices
D = Division
M = Multiplication
A = Addition
S = Subtraction

$7^2 \times 2 - (6 + 3) =$

Brackets first— 6 + 3 = 9

Orders/indices second—$7^2 = 49$

Division/Multiplication next—49 x 2 = 98

Addition/Subtraction last—98 - 9 = 89

You might not see all the BODMAS steps in one questions so you just need to figure which step must come first, for example:

60-42÷6 =

If completed in left to right order the answer would be 3—this is IN-CORRECT!

Under BODMAS 42 ÷6 must be completed first (42÷6 = 7) then this answer taken away from 60 so the CORRECT answer is 53.

## Example SATs questions

Write these in order of size, starting with the smallest.

$\frac{3}{4}$ 0.34 0.7 43%

smallest

**17** In each box, circle the number that is **greater**.

| | |
|---|---|
| $1\frac{1}{2}$ 1.2 | $1\frac{5}{100}$ 1.4 |
| $1\frac{1}{4}$ 1.3 | $1\frac{3}{5}$ 1.5 |

Put a tick (✓) in **each row** to complete this table.

One has been done for you.

| | greater than $\frac{1}{2}$ | less than $\frac{1}{2}$ |
|---|---|---|
| 0.9 | ✓ | |
| 0.06 | | |
| $\frac{11}{20}$ | | |
| 0.21 | | |

**20** Adam says,

0.25 is **smaller** than $\frac{2}{5}$

Explain why he is correct.

Fractions Pointers

When **simplifying fractions,** find a common factor for the numerator and denominator then (to simplify as far as possible) use:
“Whatever I do to the bottom, I must do to the top” .

When **converting an improper fraction to mixed number** divide the denominator into the numerator. The whole number will give you the ‘whole’ part of the mixed number, any remainders should be put over the original denominator as a fraction (and then simplified if needed).

**Adding or subtracting fractions**—the denominators MUST be the same. Convert using common multiples and “Whatever I do to the bottom, I must do to the top” .

**Dividing fractions**—remember ‘Keep, change, flip’ - KCF

**Multiplying fractions by whole numbers—** put a fraction line and 1 underneath the whole number and complete the calculation—multiply the numerators then multiply the denominators

**When ordering fractions**—convert all so they have the same denominator to make it easy to put them in order but remember to write the original fraction in the answer boxes.

Examples of SATs questions

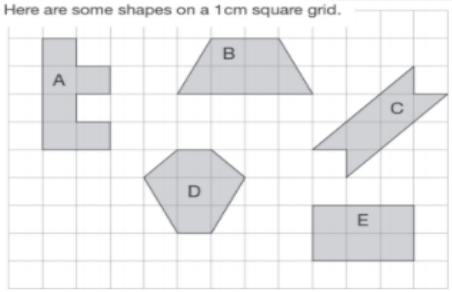

Write the letter of the shape that has the **smallest area**.

Here are some shapes on a 1 cm square grid.

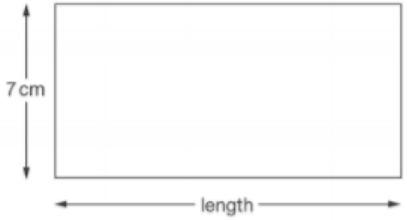

What is the **perimeter** of shape A?

cm

The perimeter of this rectangle is 50 centimetres.

Calculate the length of the rectangle.

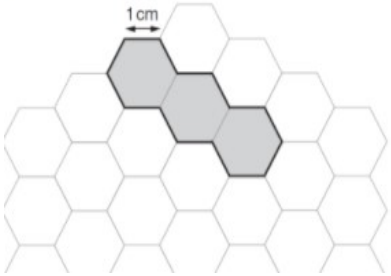

Here is a grid of regular hexagons.

The shaded shape has an area of 3 hexagons and a perimeter of 14 cm.

Draw another shape on the grid which has an **area** of 4 hexagons and a **perimeter** of 14 cm.

# Area, Perimeter and Volume

Area:

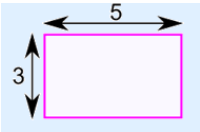

Area is the amount of space covered by a 2d shape. Area of a rectilinear shape (square, oblong) is calculated by the formula length x width. The area of a compound shape can be calculated by splitting the shape into its constituent parts, calculating their area and then adding them back together.

Assuming these are in cm 3cm x 5cm = 15cm²

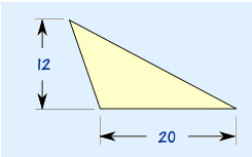

Area of a triangle is calculated by the formula (base x height) ÷ 2

(12cmx20cm) ÷ 2 = 120cm²

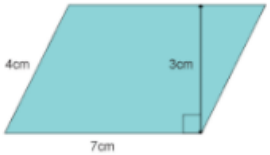

Area of a parallelogram is calculated by the formula base x height.

3cm x 7cm = 21cm²

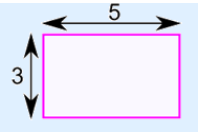

Perimeter is the total outside length of sides of a shape added together

So the perimeter for this shape would be 16cm as the two longer sides are 5cm and the two shorter sides are 3cm.

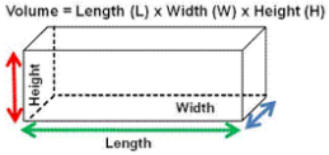

Volume is the internal space of a 3d object (i.e. how much it could contain). It is calculated by the formula length x width x height.

So if h = 3cm, width = 2cm and l = 6cm the volume would be:

3 x 2 x 6 = 36cm³

# Example SATs questions

Circle the fraction that is greater than $\frac{1}{2}$ but less than $\frac{3}{4}$

$\frac{7}{8}$ $\frac{2}{5}$ $\frac{1}{3}$ $\frac{5}{8}$ $\frac{3}{6}$

$\frac{4}{6} \times \frac{3}{5} =$

$\frac{5}{8} \div 2 =$

Two of the fractions below are **equivalent**.

Circle them.

$\frac{2}{3}$ $\frac{6}{10}$ $\frac{9}{12}$ $\frac{10}{15}$ $\frac{16}{20}$

**23**

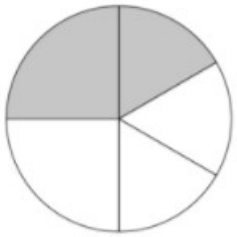

In this circle, $\frac{1}{4}$ and $\frac{1}{6}$ are shaded.

What fraction of the whole circle is **not** shaded?

Write these fractions in order of size starting with the smallest.

$\frac{3}{4}$ $\frac{3}{5}$ $\frac{9}{10}$ $\frac{17}{20}$

smallest

# Units of Measurement

## Metric

| Length/Distance | Weight/Mass | Volume |
|---|---|---|
| 1km = 1000m | 1 tonne = 1000kg | 1L = 1000ml |
| 1m = 100cm | 1kg = 1000g | 1L = 100cl |
| 1cm = 10mm | | 1cl = 10ml |
| 1m = 1000mm | | |
| 1/2 km=500m | 1/2 tonne = 500kg | 1/2L = 500ml |
| 1/2 m = 50cm | 1/2kg = 500g | 3/4L = 750ml |
| 1/2/cm = 5mm | 3/4 kg = 750g | 1/4 L = 250ml |
| 3/4 km = 750m | 1/4 kg = 250g | |
| 3/4 m = 75cm | | |
| 3/4 cm = 7.5mm | | |
| 1/4/km = 250m | | |
| 1/4 m = 25cm | | |
| 1/4 cm = 2.5mm | | |

## Imperial

| | | |
|---|---|---|
| 1 mile = 1760 yards | 1 stone = 14 pounds (lb) | 1 gallon = 8 pints |
| 1 yard = 3 feet | 1 lb = 16 ounces (oz) | |
| 1 foot = 12 inches | | |

## Metric/Imperial conversion (rough)

2.5cm = 1 inch

8km = 5 miles

500g = 1lb

# Example SATs questions

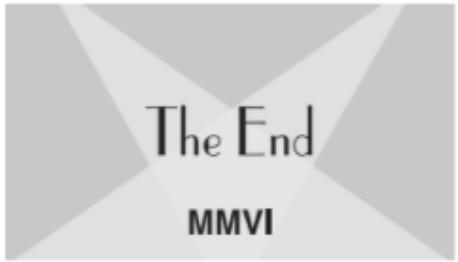

At the end of a film, the year is given in Roman numerals.

Write the year MMVI in **figures**.

Here is a number written in Roman numerals.

CXV

Write the number in figures.

## Roman Numerals

| Arabic Numeral | Roman Numeral |
|---|---|
| 1 | I |
| 2 | II |
| 3 | III |
| 4 | IV |
| 5 | V |
| 6 | VI |
| 7 | VII |
| 8 | VIII |
| 9 | IX |
| 10 | X |
| 20 | XX |
| 30 | XXX |
| 40 | XL |
| 50 | L |
| 60 | LX |
| 70 | LXX |
| 80 | LXXX |
| 90 | XC |
| 100 | C |
| 500 | D |
| 1000 | M |

## Example SATs questions

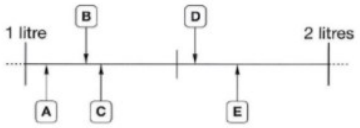

Here are five letters on a scale.

Match each letter to one of the capacities in the list below

| | |
|---|---|
| 1200 *ml* | ☐ |
| 1.7 *l* | ☐ |
| $1\frac{1}{4}$ *l* | ☐ |
| 1560 *ml* | ☐ |
| 1.07 *l* | ☐ |

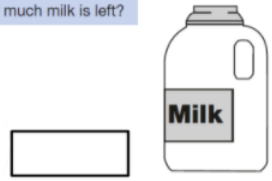

A bottle contains 568 millilitres of milk.

Jack pours out **half a litre**.

How much milk is left?

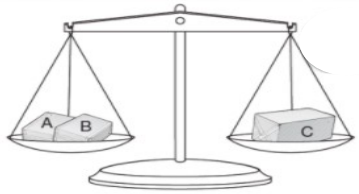

Amir has three parcels.

Parcels A and B together weigh the same as parcel C.

The three parcels weigh 800 grams altogether.

Parcel A weighs 250 g.

How much does parcel B weigh?